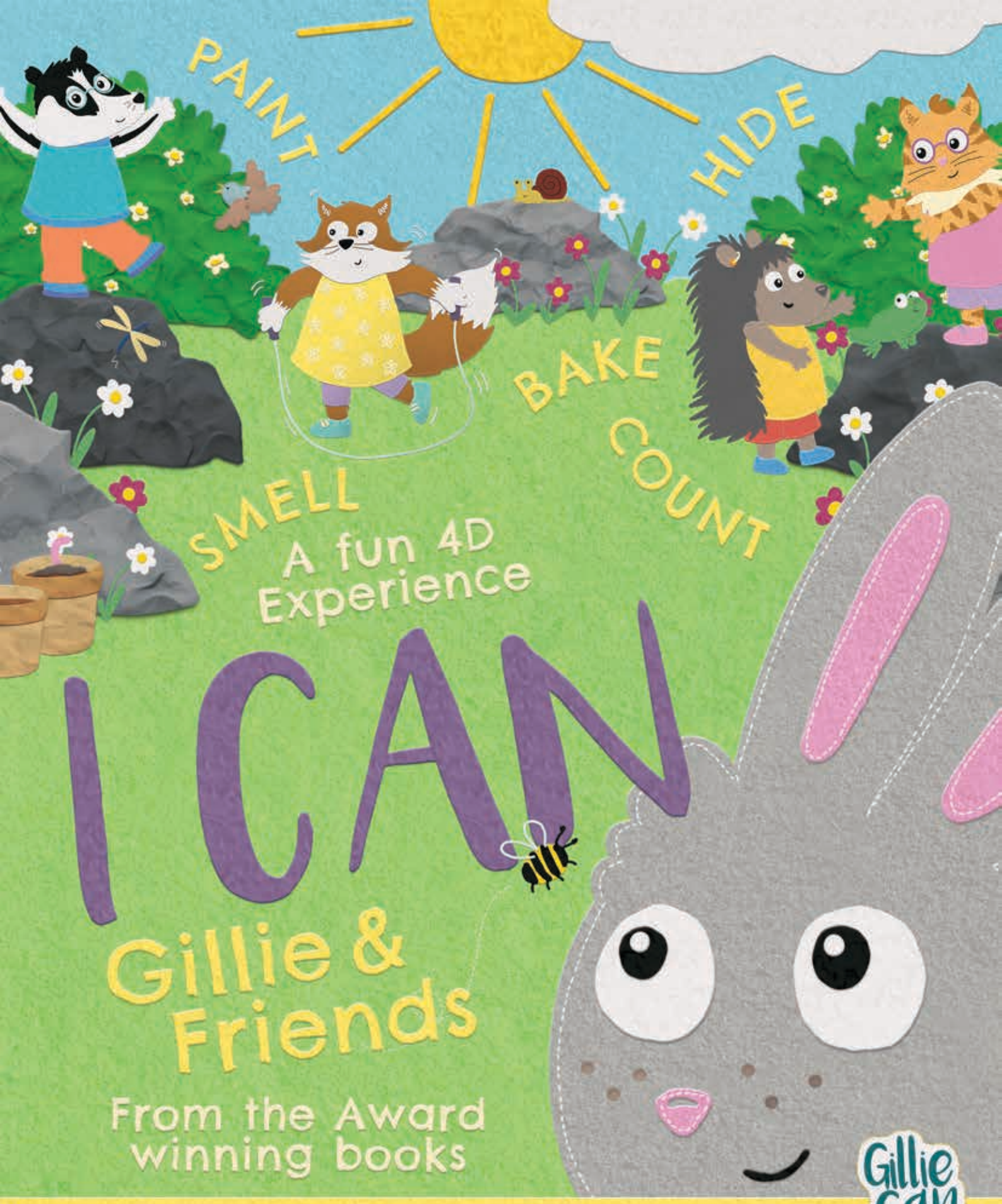

This workbook belongs to: .....

Gillie Can Share

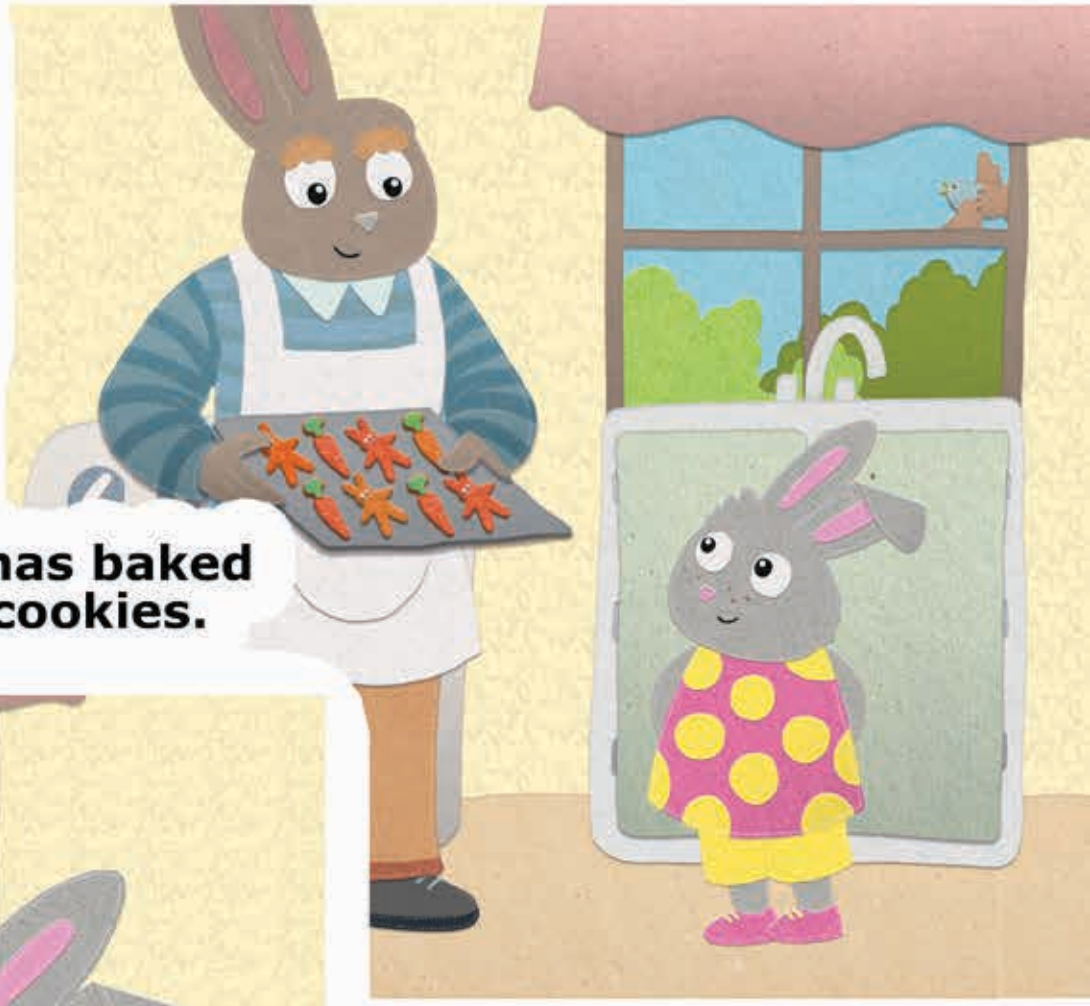

Gillie's daddy has baked some carrot cookies.

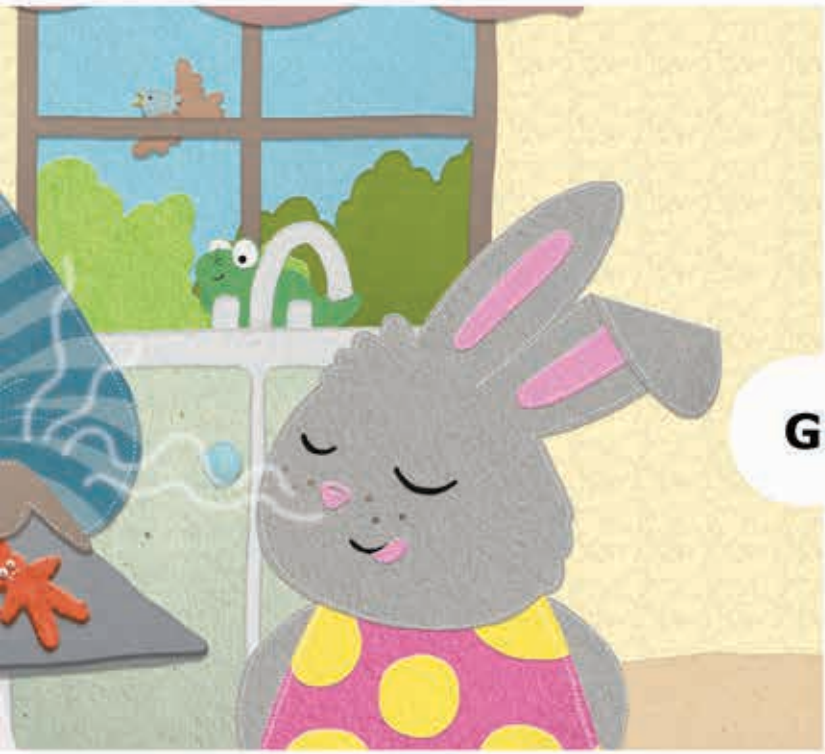

Gillie wants to share them. Let's see who she shares them with.

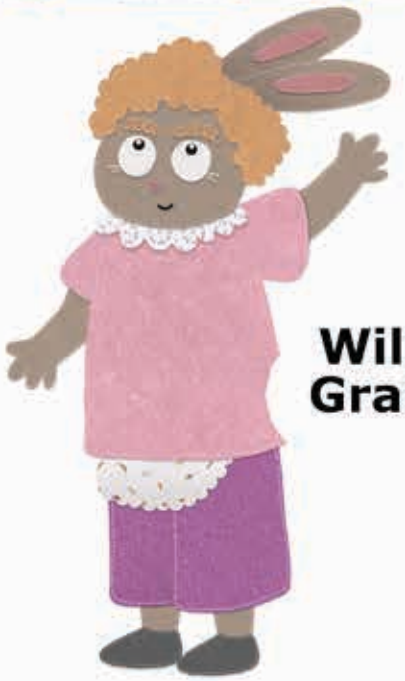

Will it be Grandma?

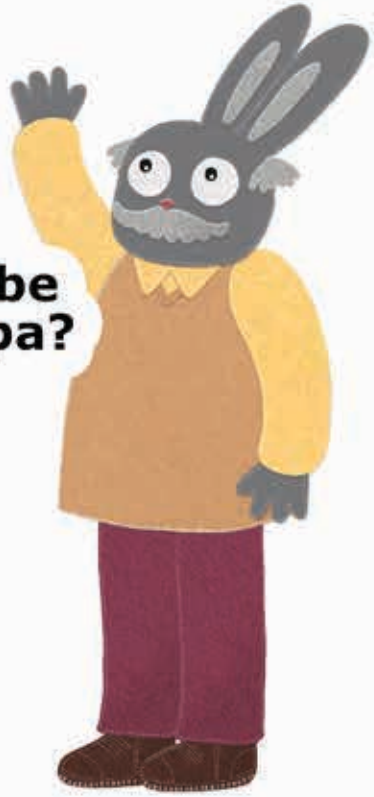

Will it be Grandpa?

Hop, hop, hop.
Hop, hop, hop.

Where's Gillie off to?

Can you
hop with Gillie?

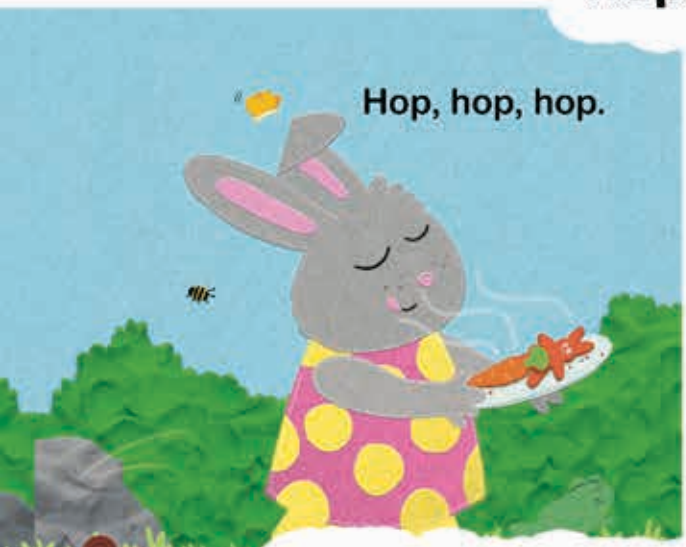

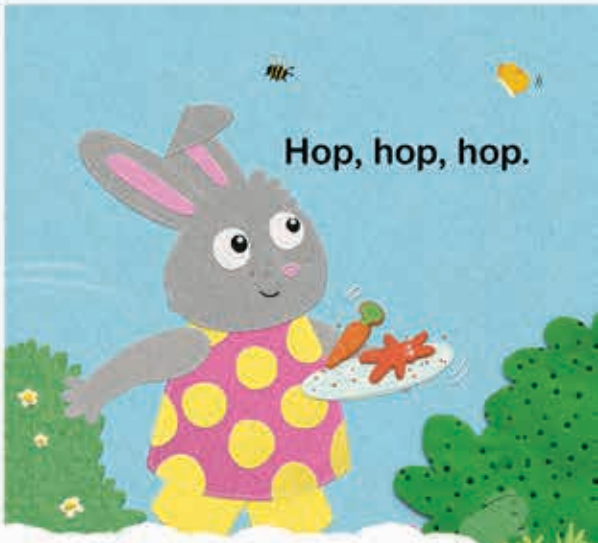

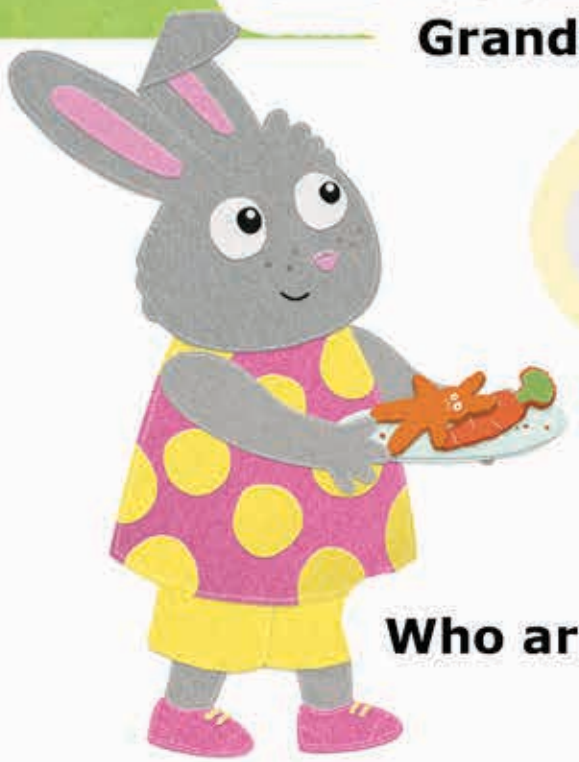

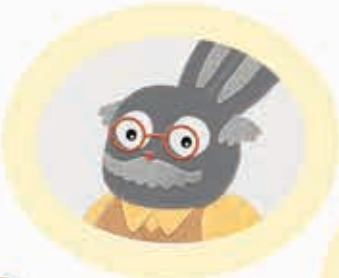

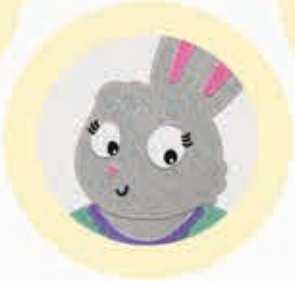

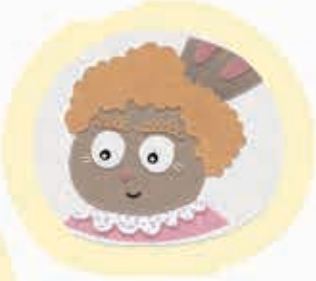

Gillie has two cookies for Grandpa, two for
Grandma and two for mummy.

There are another two.

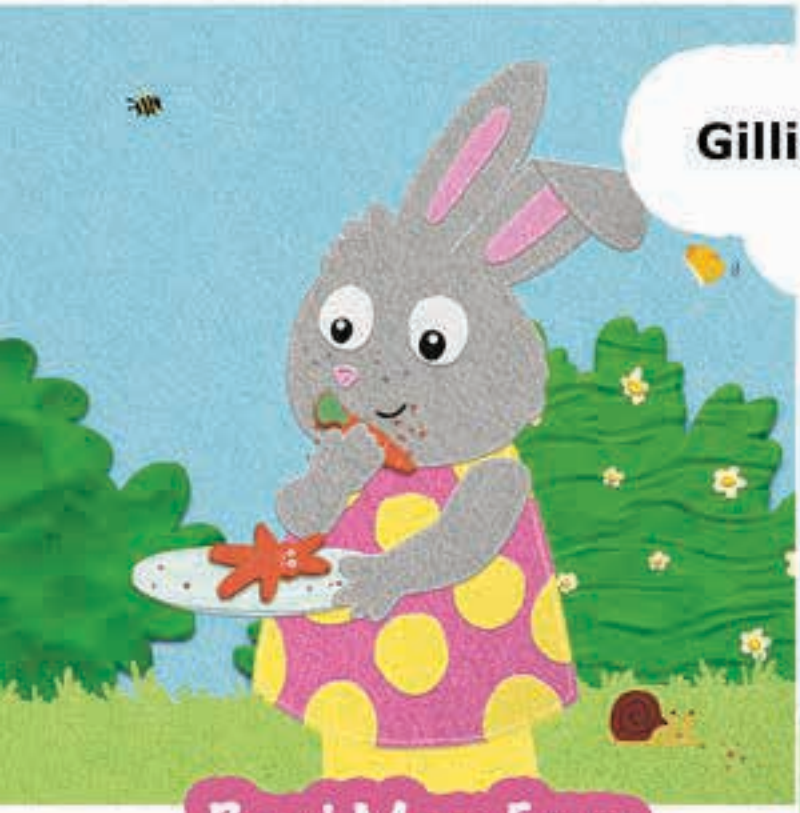

Who are these for? Can you guess who?

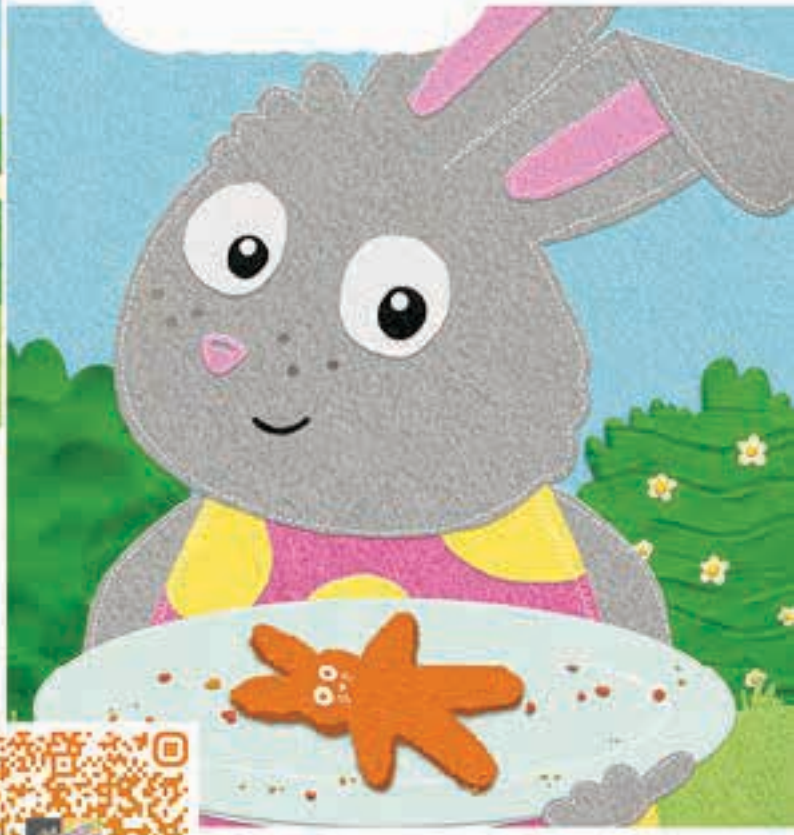

Gillie eats one of the cookies and the other one is

FOR YOU!

Read More From Gillie & Friends

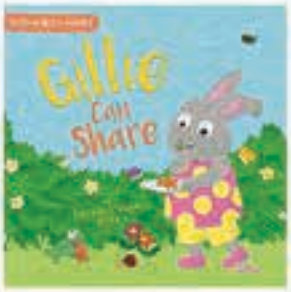

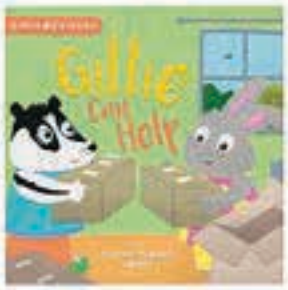

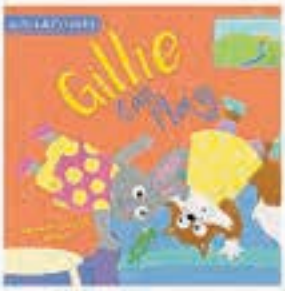

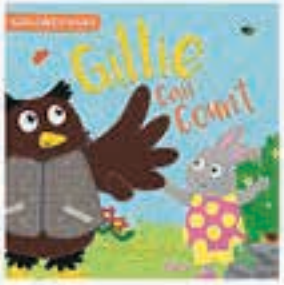

Colour me in

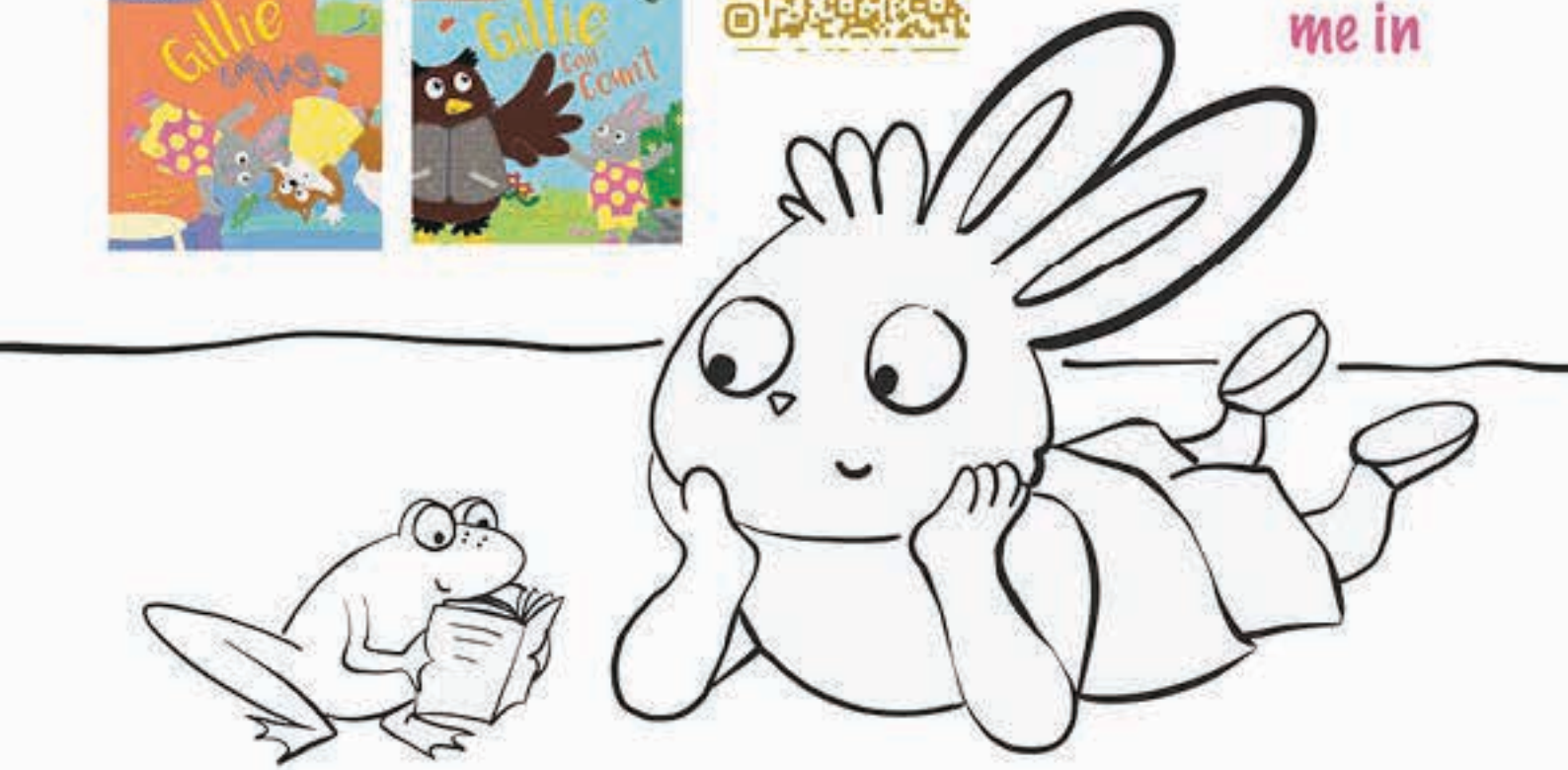

STRAWBERRY HUNT

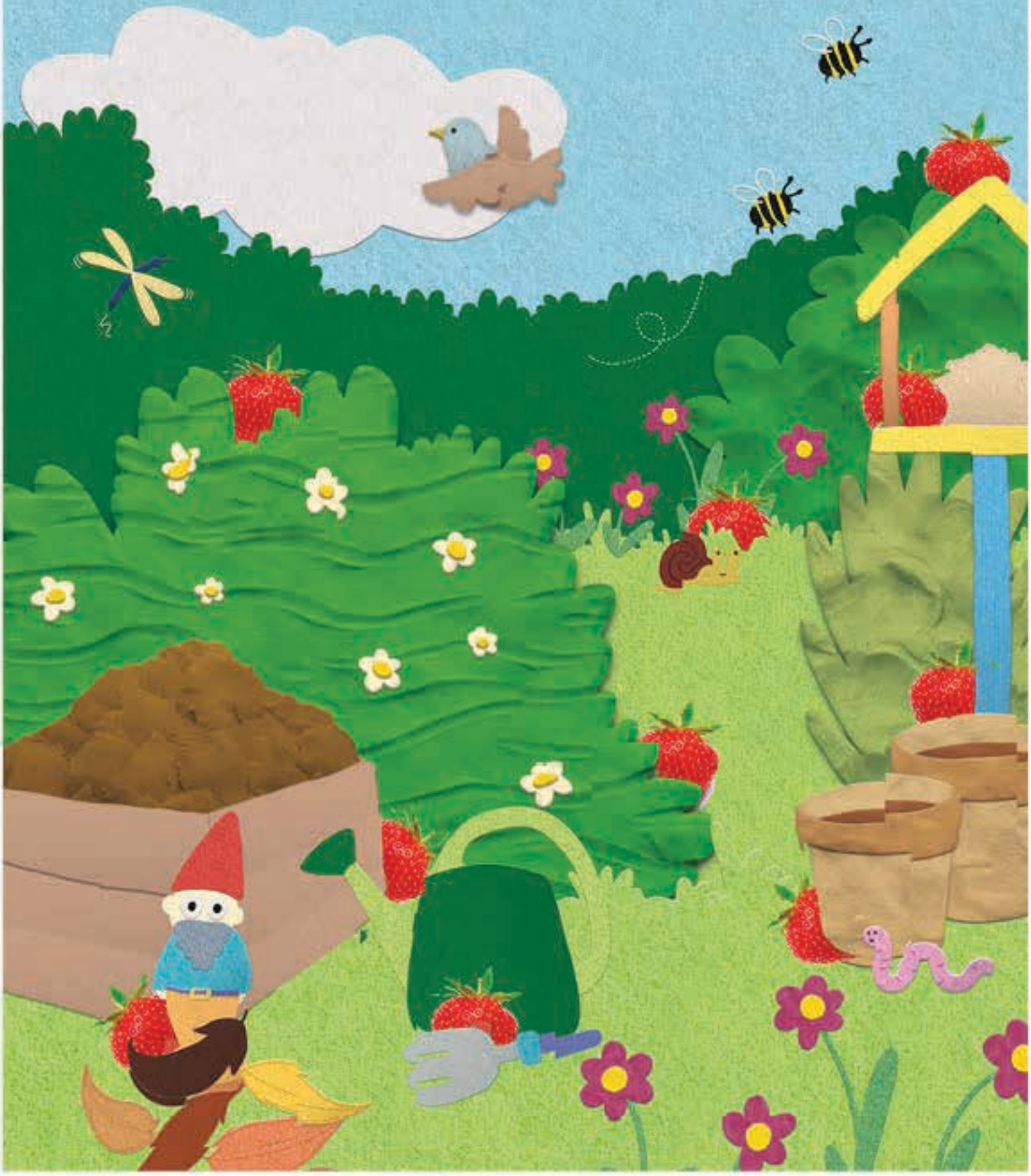

Can you find 10 strawberries in grandma's garden?

Counting with Ozzy

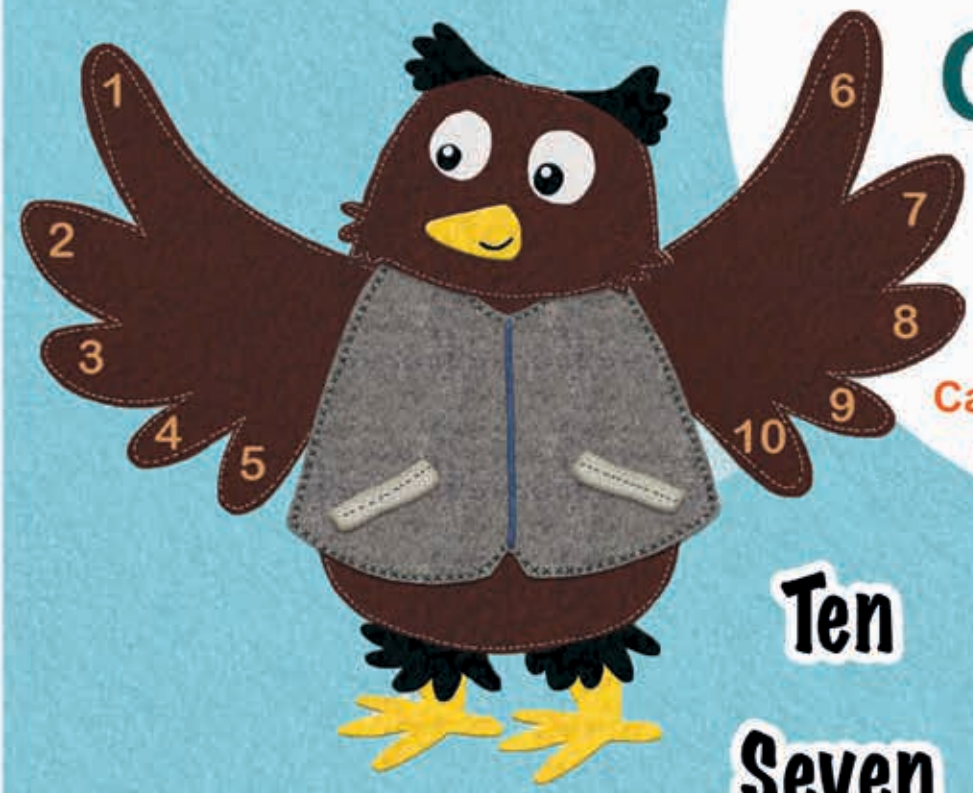

Can you match the written words to the numbers?

Ten

Seven

Three

One

Two

Four

Six

Eight

Five

Nine

10

7

2

1

3

6

5

4

8

9

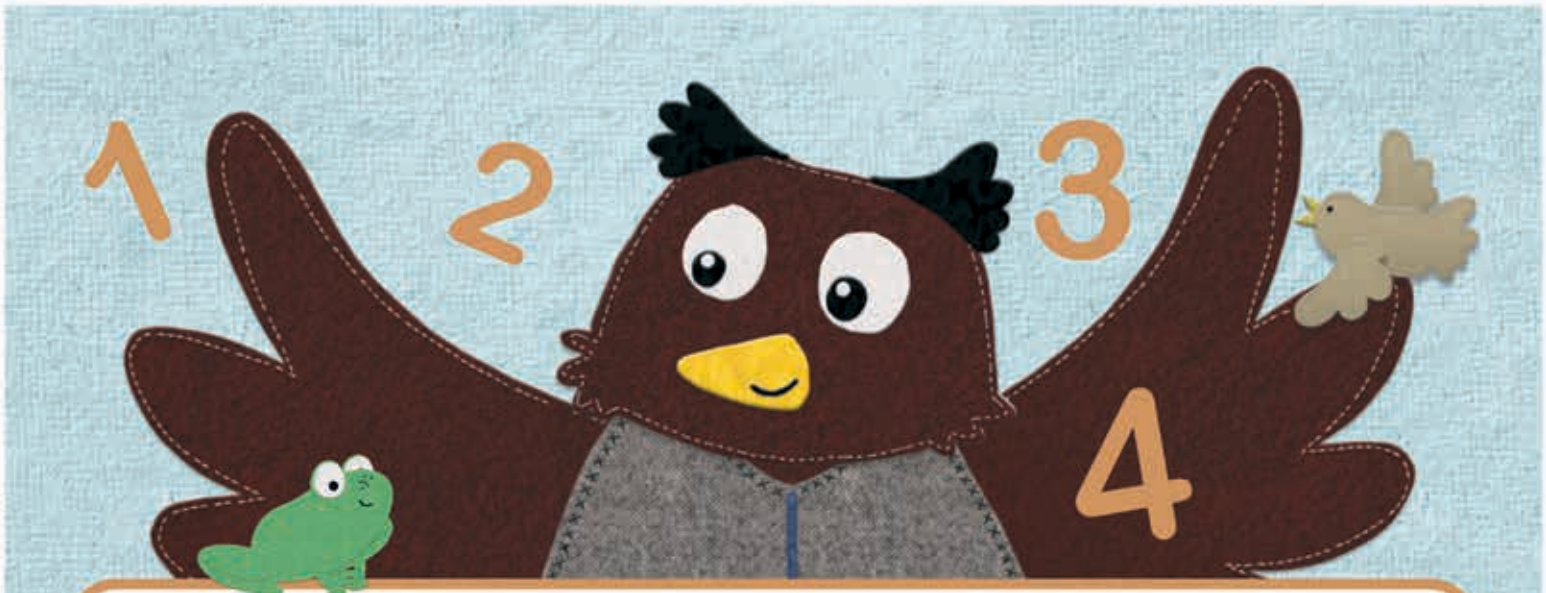

Use your fingers to count the numbers together and then write the words in the boxes.

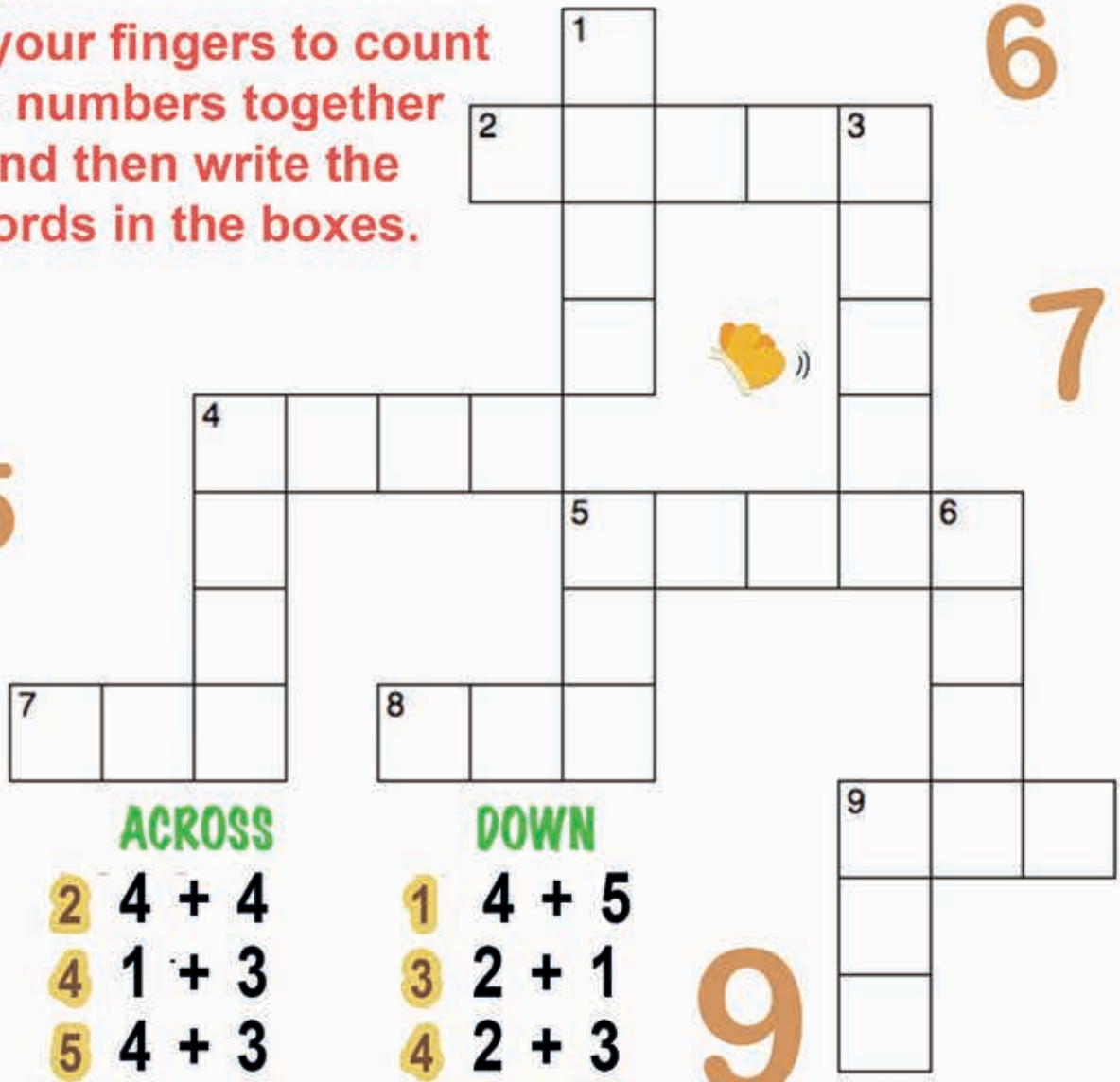

ACROSS

2 4 + 4
4 1 + 3
5 4 + 3
7 0 + 1
8 3 + 3
9 5 + 5

DOWN

1 4 + 5
3 2 + 1
4 2 + 3
5 4 + 2
6 5 + 4
9 1 + 1

Find the words in the puzzle. Words are hidden ↓ and →

bluebird gillie tree butterfly

grass worm flower pot

fork rake frances ~~snail~~

f	t	r	e	e	q	y	n	g	o	r	b
l	n	g	i	l	l	i	e	r	p	p	l
o	f	i	f	o	r	k	r	a	l	o	u
w	f	r	a	n	c	e	s	s	i	t	e
e	w	o	r	m	w	i	t	s	g	b	b
r	b	u	t	t	e	r	f	l	y	g	i
q	q	c	u	i	r	a	k	e	q	o	r
h	f	n	x	s	n	a	i	l	i	n	d

How many garden features and creatures can you count and colour?

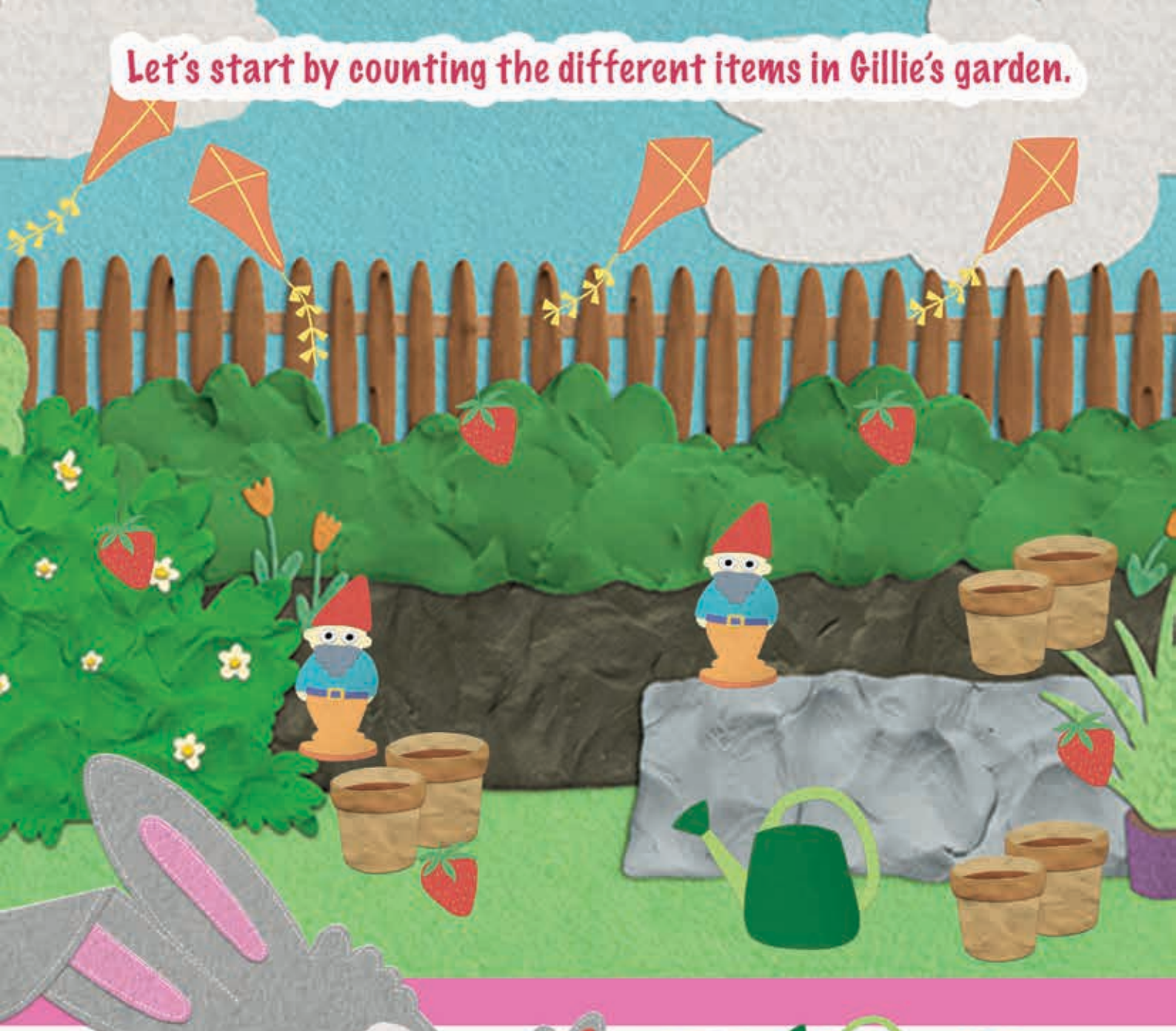

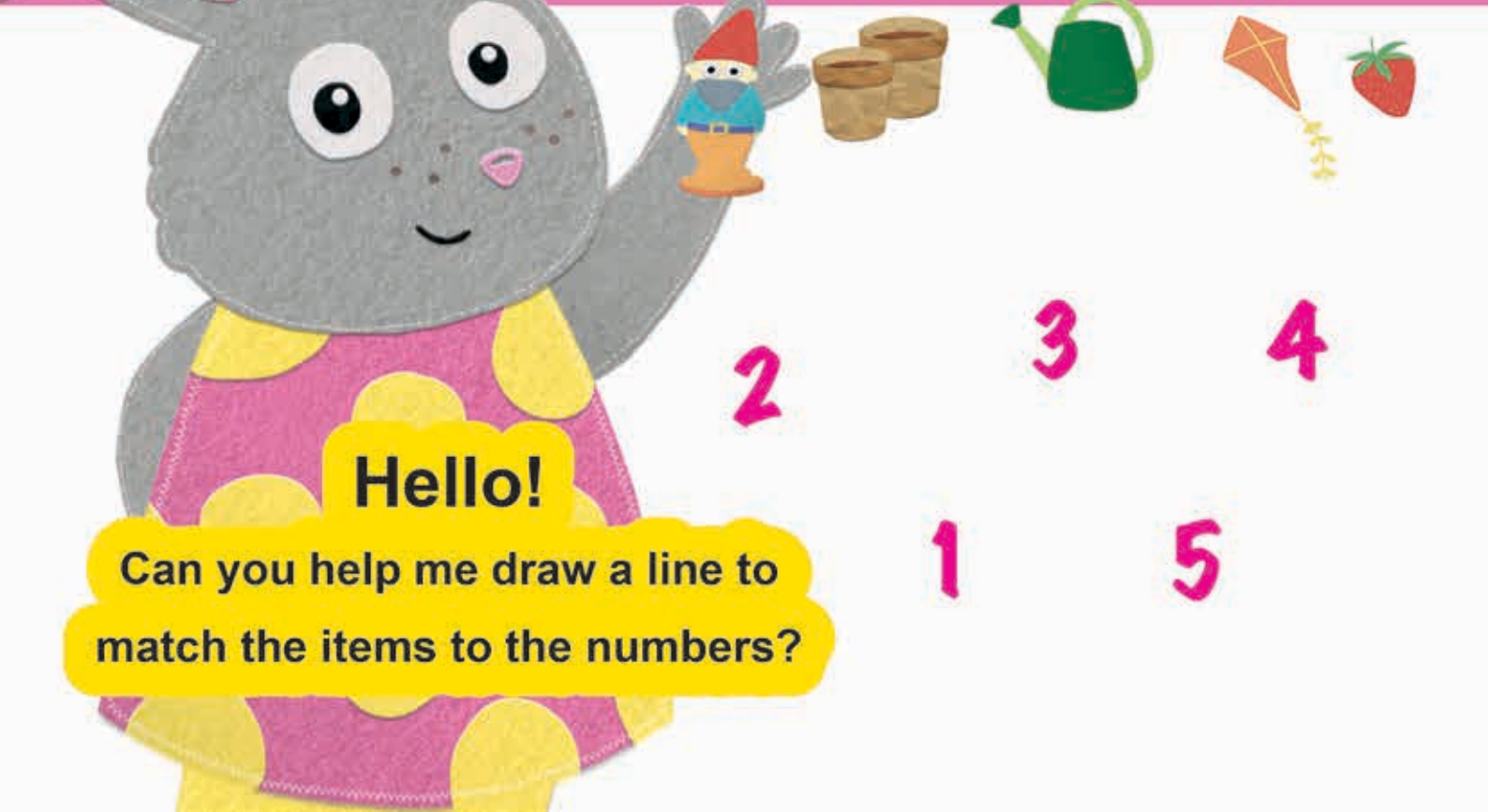

Let's start by counting the different items in Gillie's garden.

Hello!

Can you help me draw a line to match the items to the numbers?

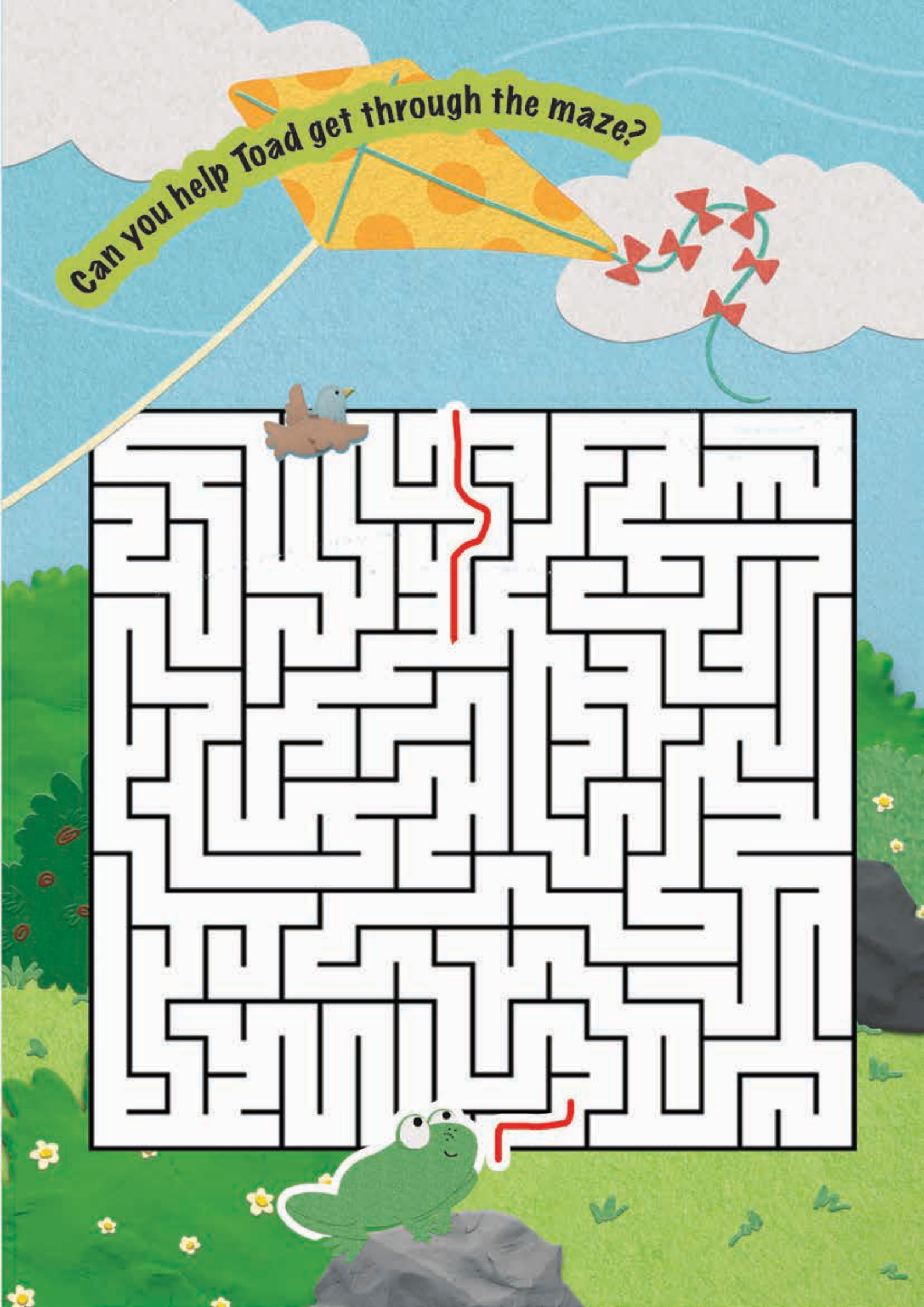

Can you help Toad get through the maze?

Follow the dots and colour in!

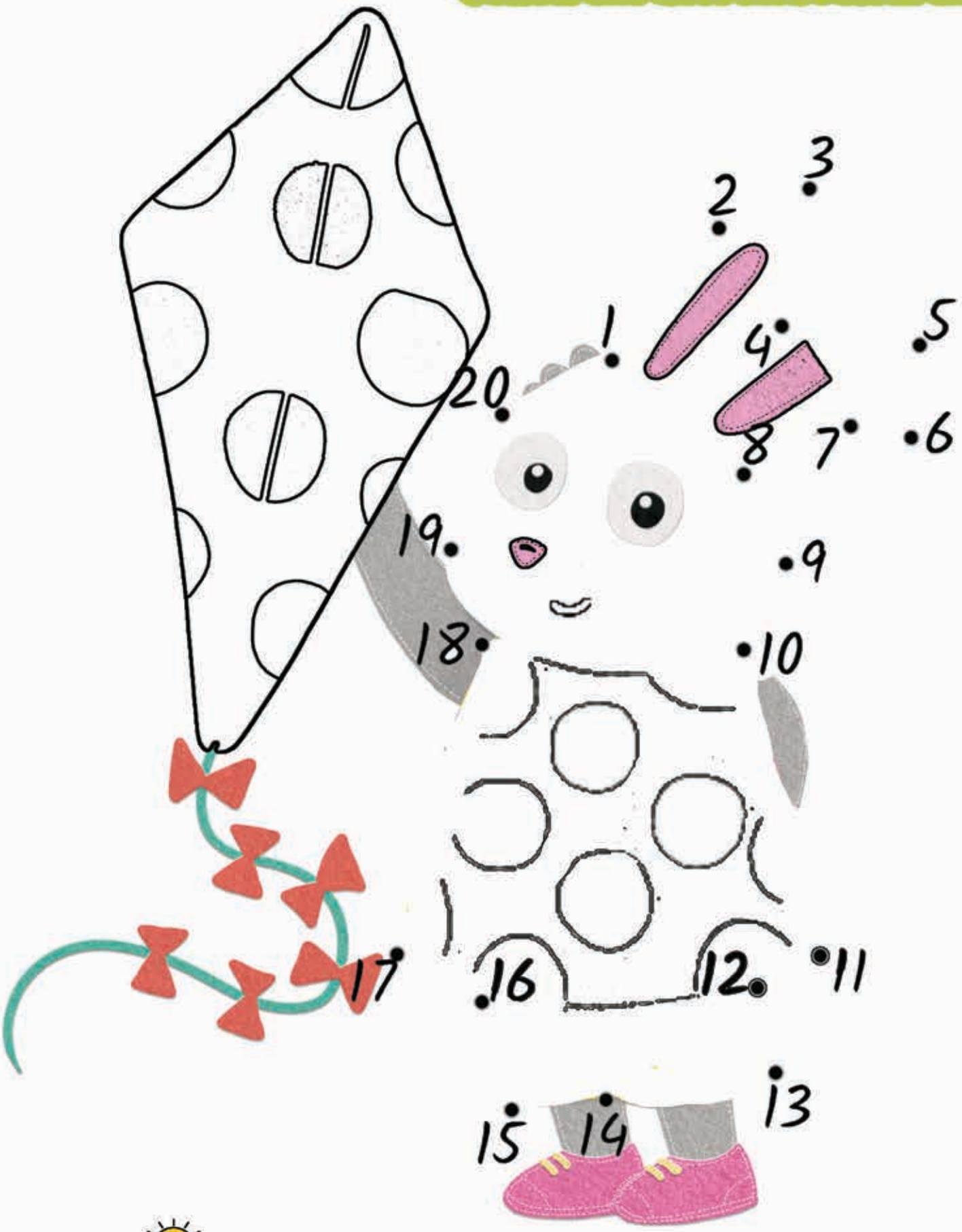

Parent Tips

Dot-to-dot puzzles and mazes can help your child improve their fine motor skills by learning how to grip a pen or pencil. They help with hand-eye coordination and help them concentrate.

ABC Phonics Fun

Can you crack the code?

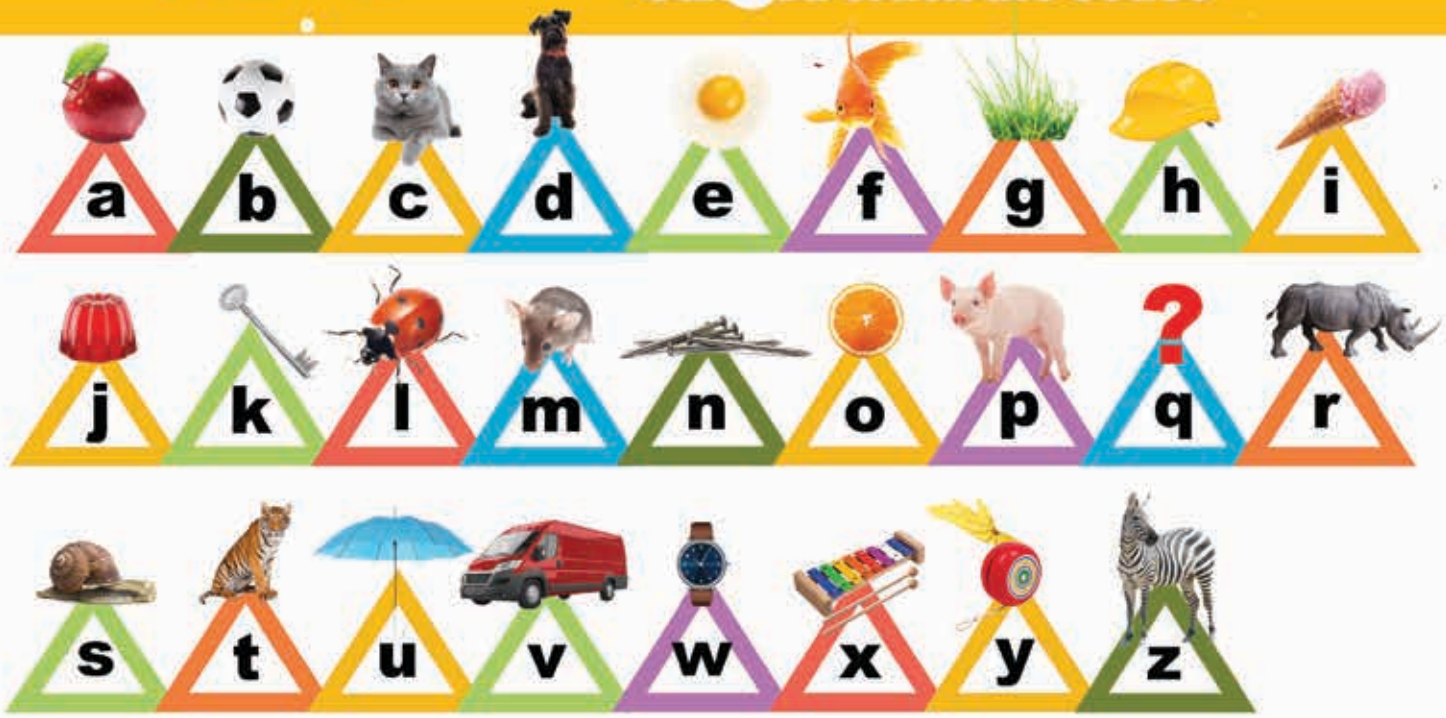

Finish the sentence: **Gillie and friends...**

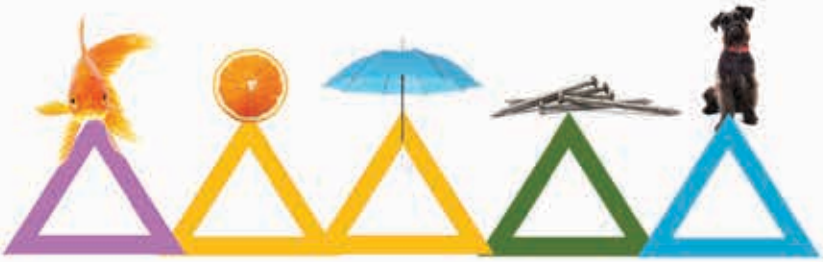

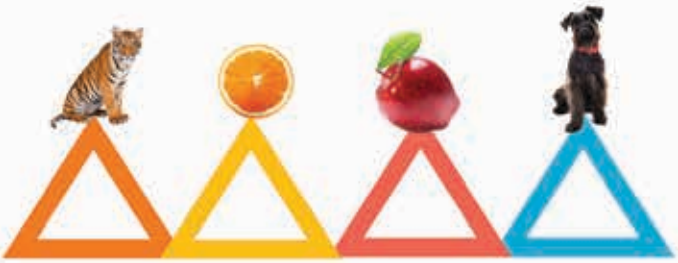

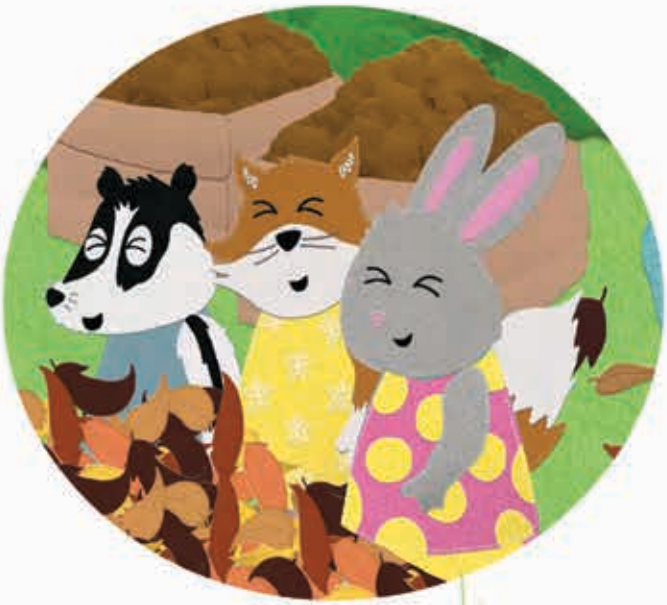

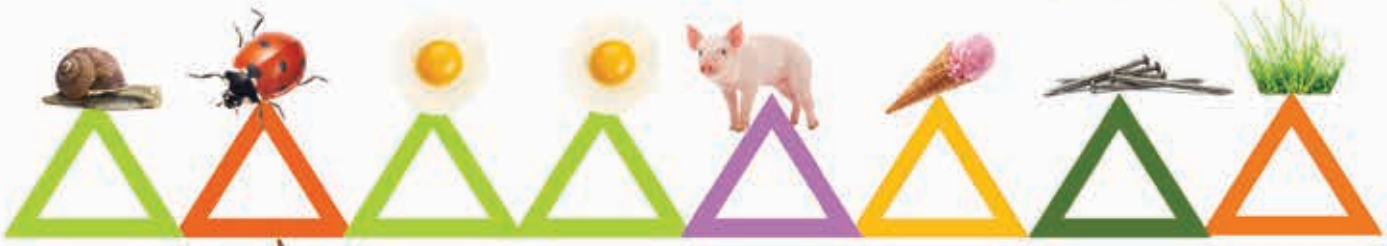

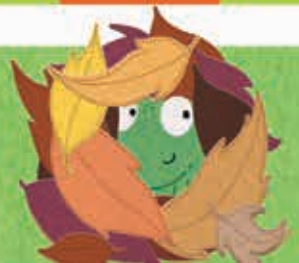

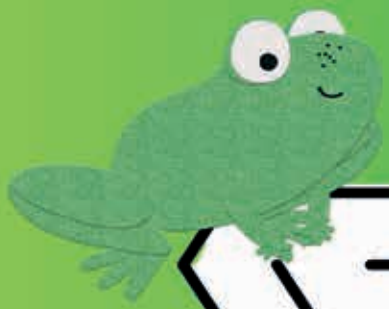

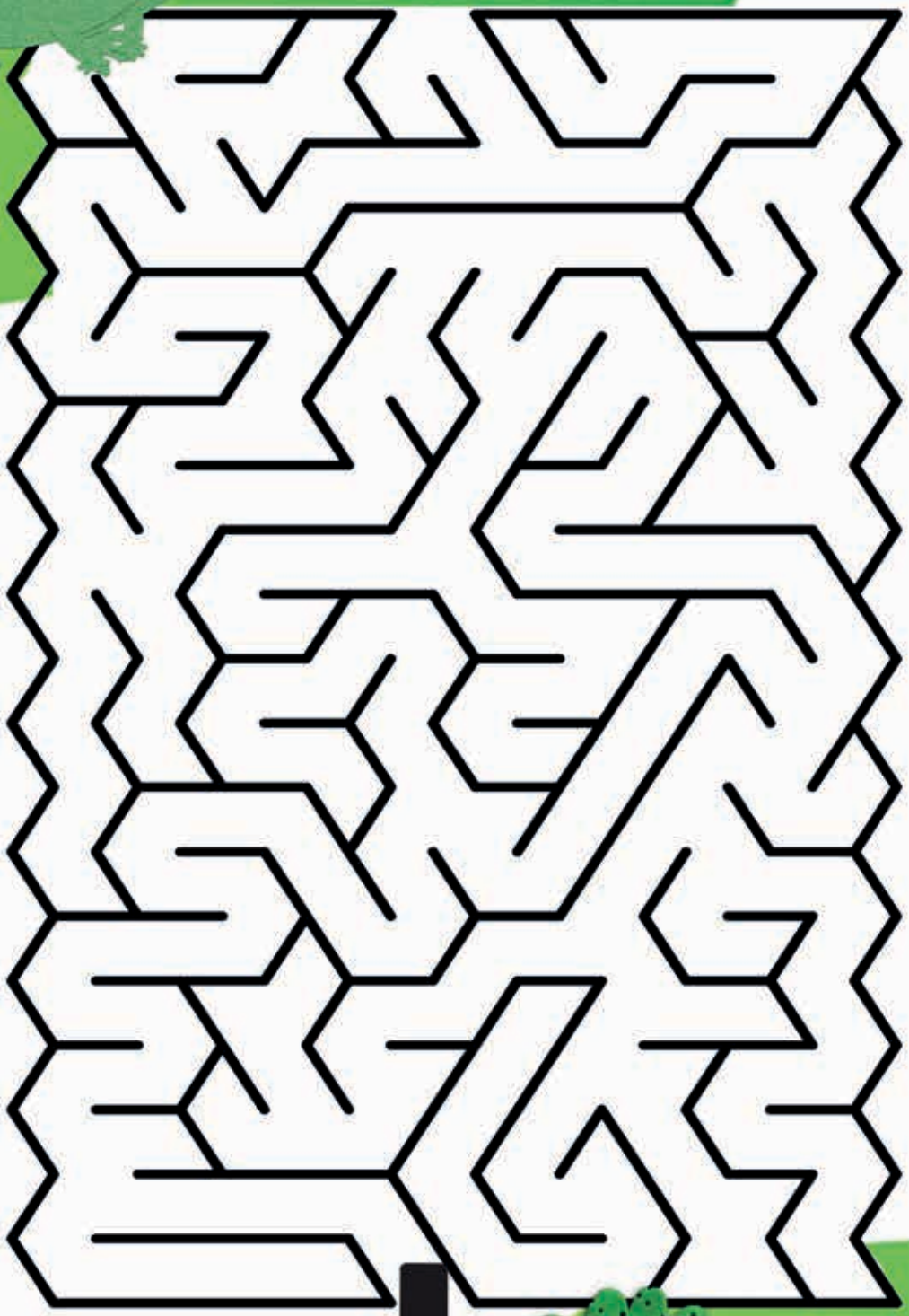

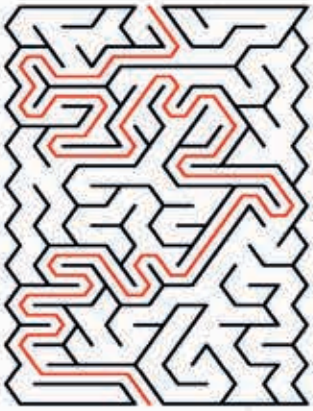

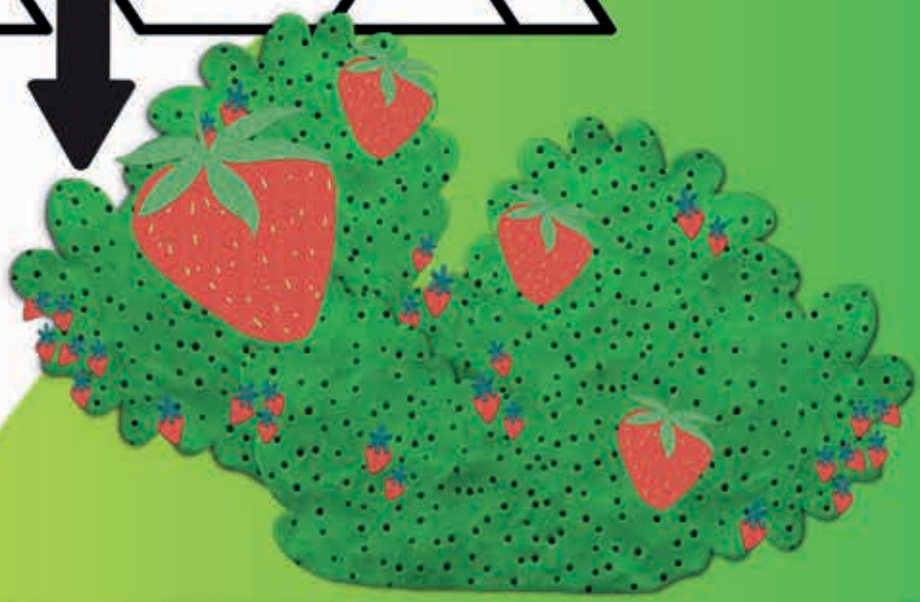

Can you help Toad get through the maze to the strawberries?

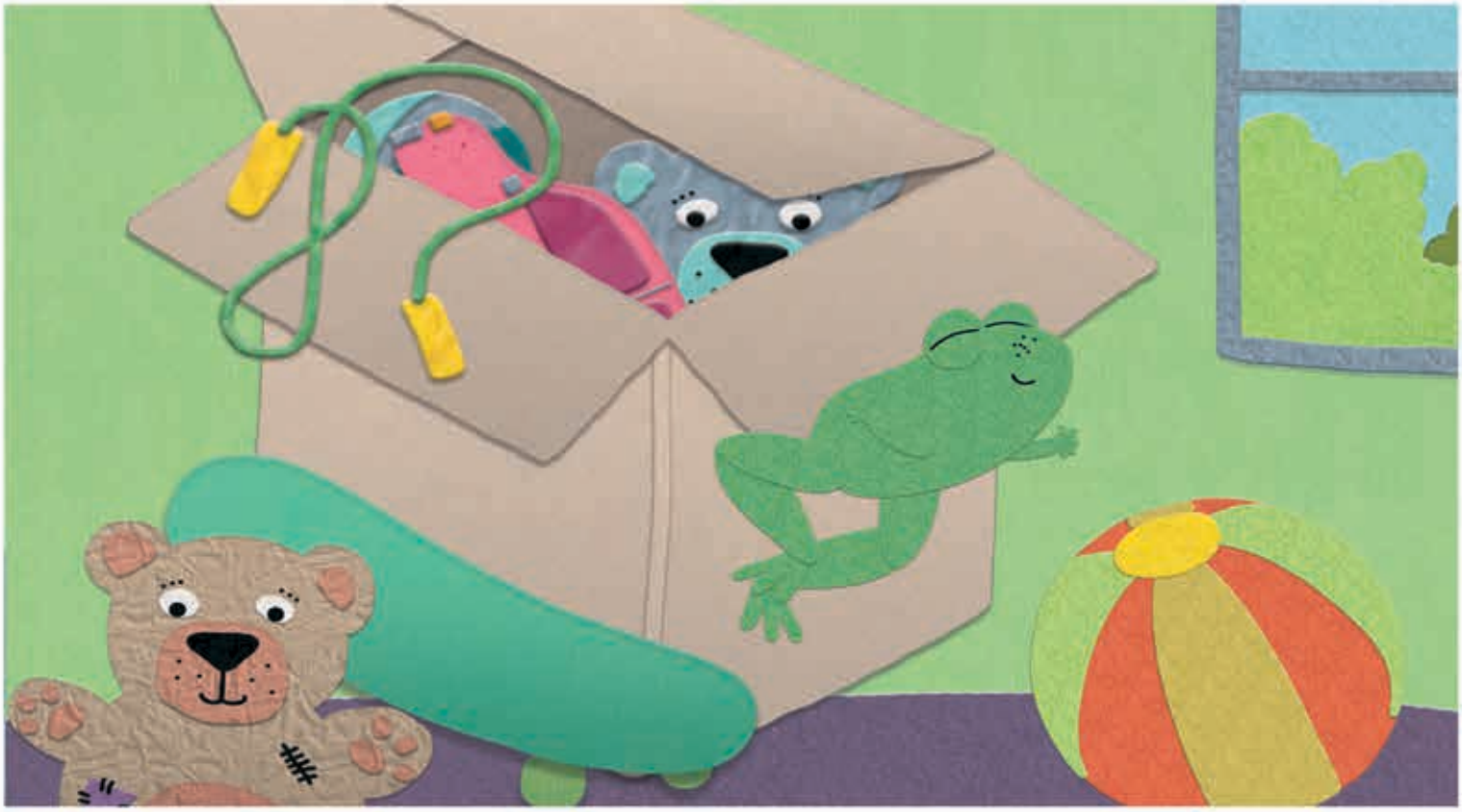

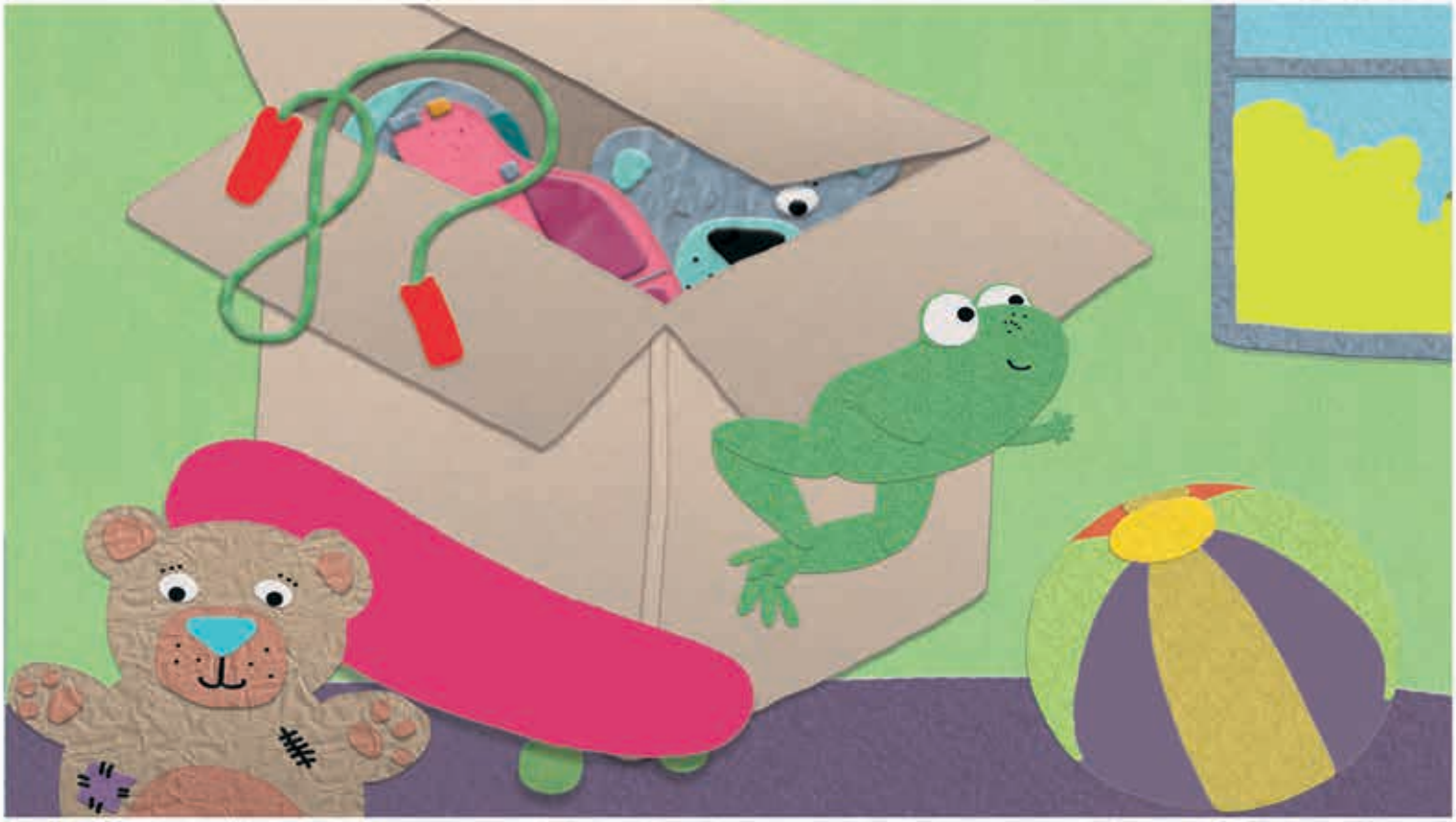

Toad loves to play with the toys, but can you spot the differences between the two pictures?

Can you find seven differences?

ABC Phonics Fun

Can you crack the code?

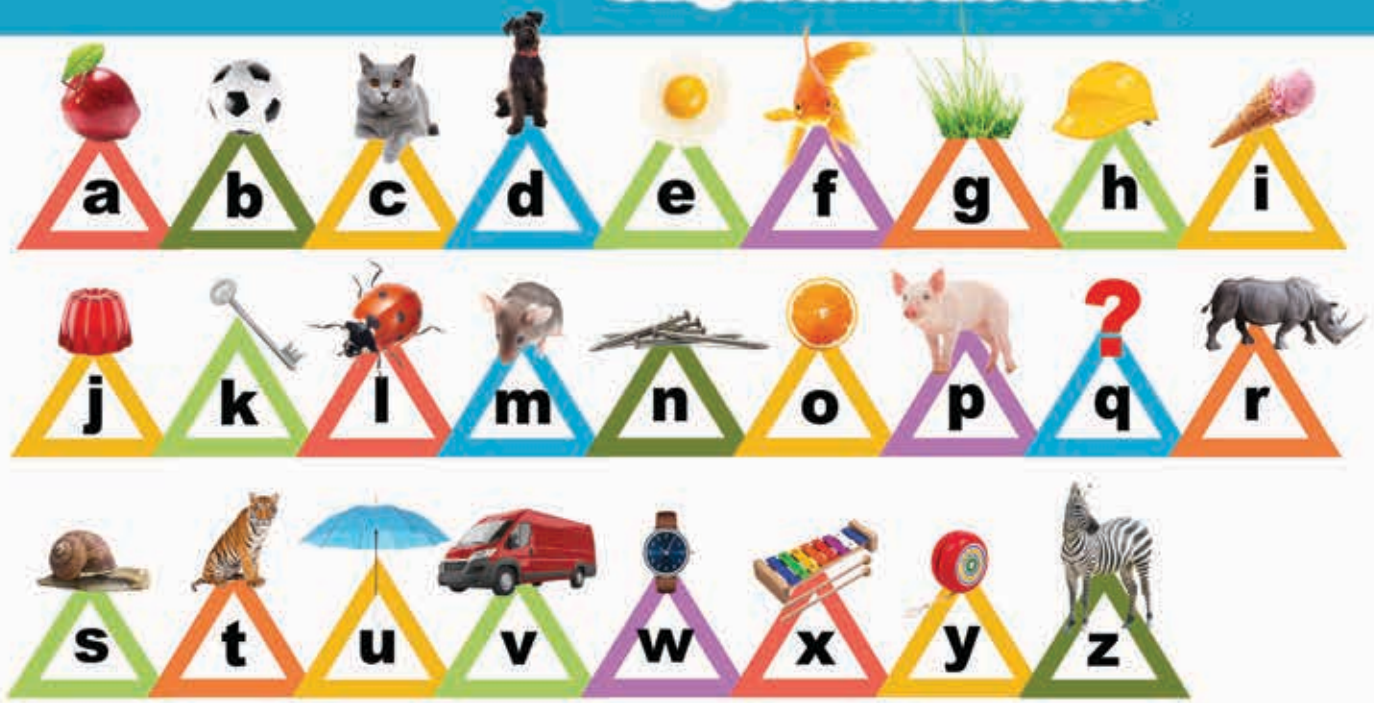

Finish the sentence: **On a windy day Gillie...**

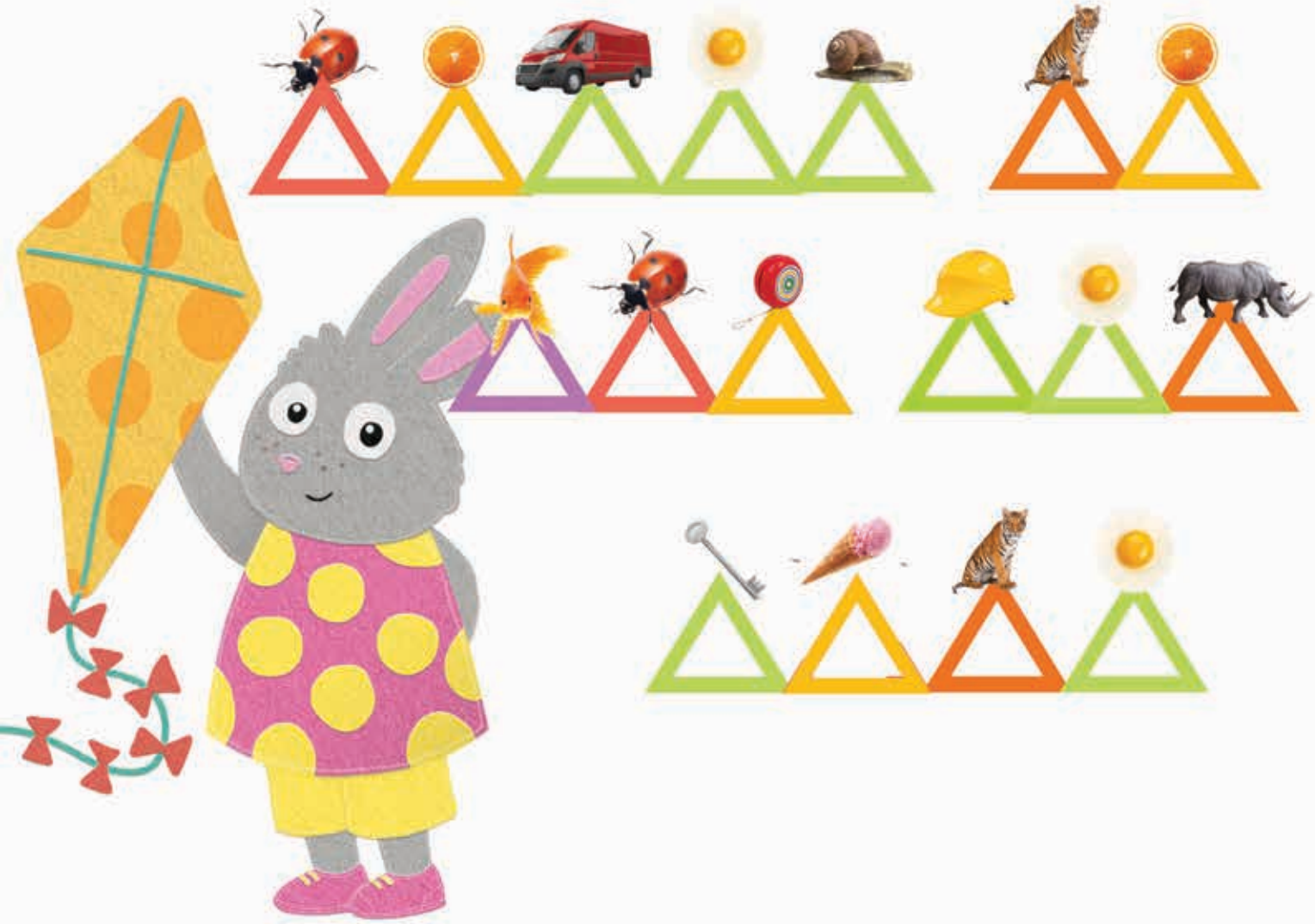

Find the following words in the puzzle.
Words are hidden → and ↓ .

s	d	l	x	b	u	n	j	u	m	p	p
k	q	e	r	w	u	a	a	b	p	w	l
i	n	a	f	w	i	n	d	y	r	i	a
t	w	v	b	l	o	w	i	n	g	f	y
e	s	e	t	o	a	d	j	u	e	j	i
e	z	s	m	t	r	e	e	f	d	p	n
g	a	r	d	e	n	r	a	n	h	y	g
b	p	z	n	b	f	l	y	i	n	g	i

blowing kite tree flying windy

garden leaves playing ~~jump~~

Parent Tips

Word searches are a fantastic resource for learning language, memory and visual perception.

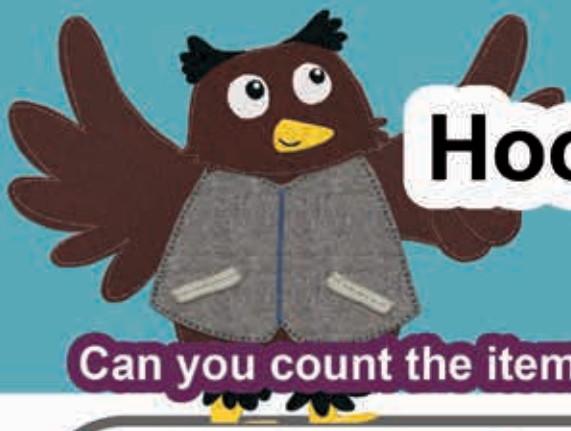

Hoot Hoot Hello Again!

Let's practice our counting.

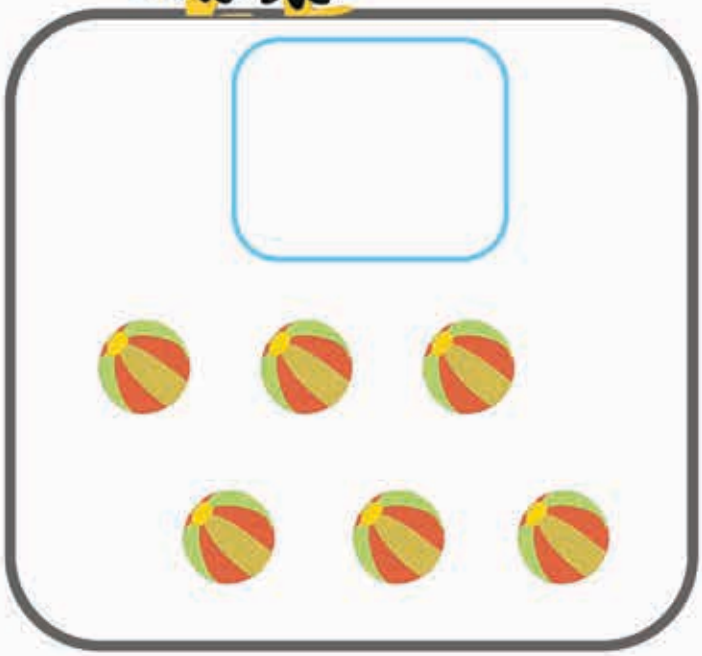

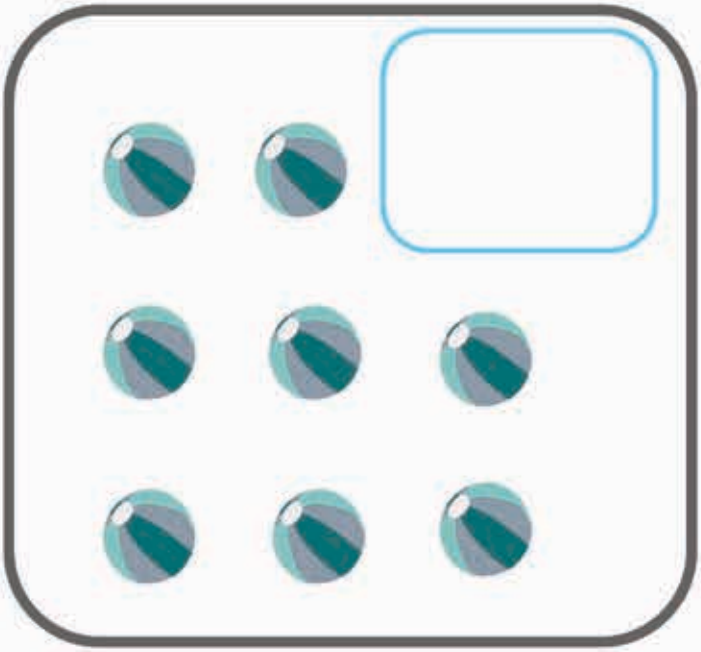

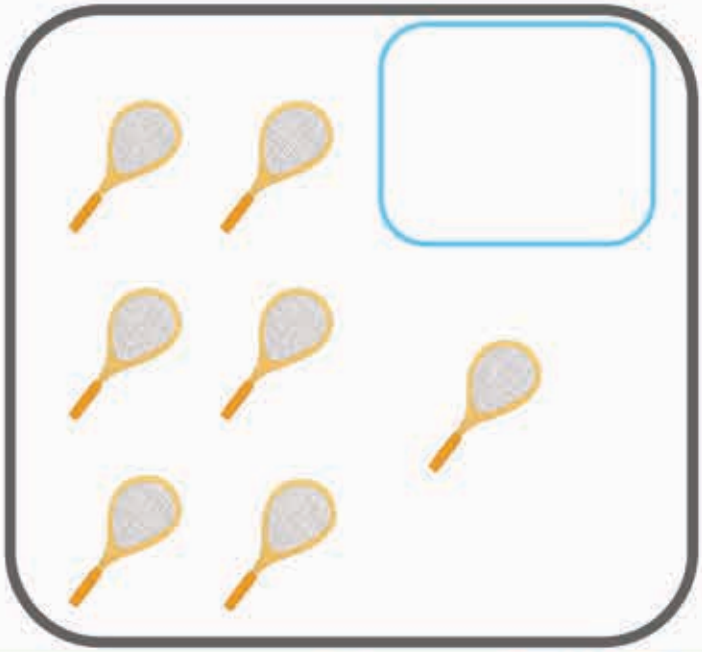

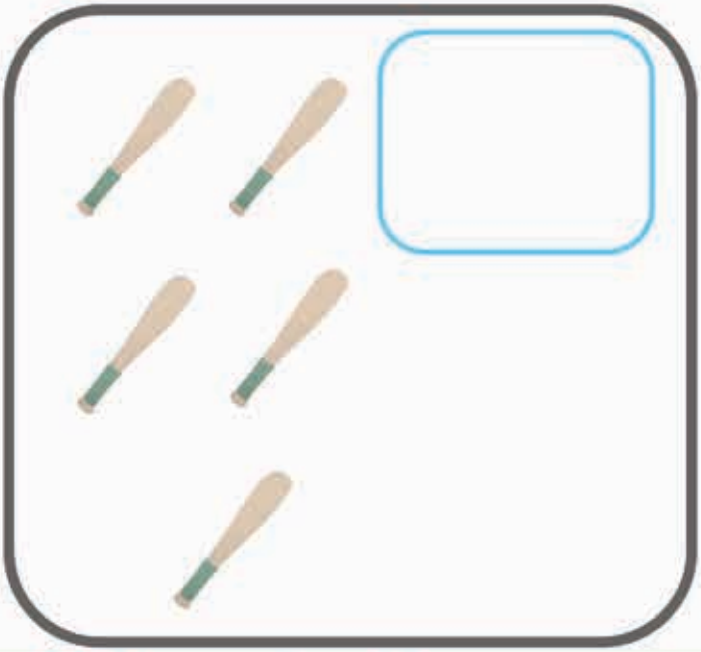

Can you count the items and write the number in the box?

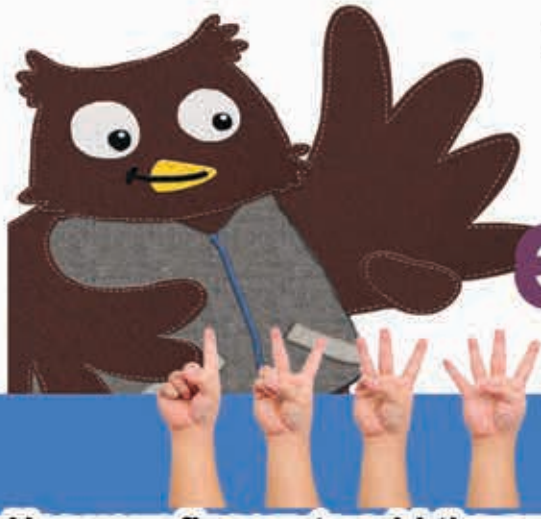

Can you fill in the missing numbers?

0, ☐ 3, 4, 5 ☐ 8, 9, ☐ 12

When we use addition, we are adding one lot to another.

For example,

3 + 2 is the same as 2 + 3

Use your fingers to add the numbers together and circle the correct answer.

5 + 5 =

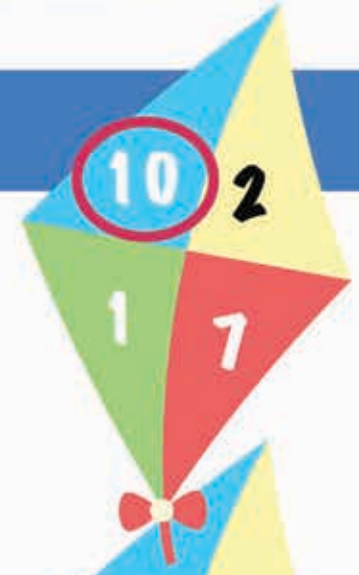

2 + 3 is the same as 3 + 2 =

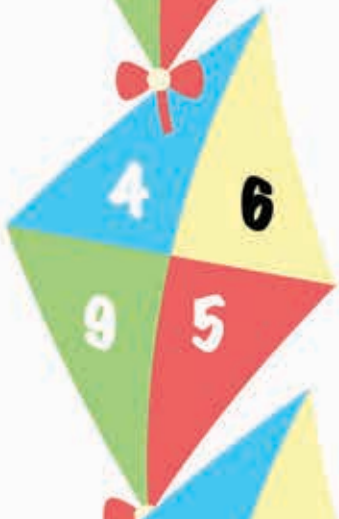

4 + 3 is the same as 3 + 4 =

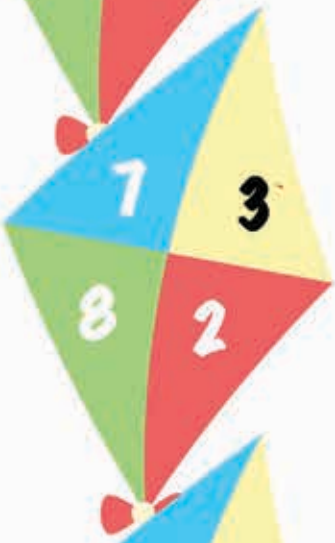

4 + 5 is the same as 5 + 4 =

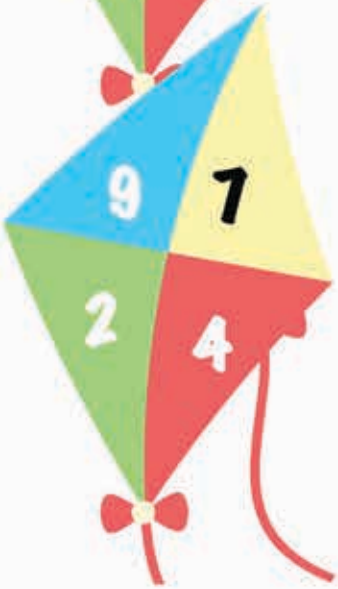

Parent Tips

Any number added to another is the same in reverse.